AMC 8 1992

www.artofproblemsolving.com/community/c4775

by Binomial-theorem, rrusczyk

1 $\dfrac{10-9+8-7+6-5+4-3+2-1}{1-2+3-4+5-6+7-8+9}=$

(A) -1 (B) 1 (C) 5 (D) 9 (E) 10

---

2 Which of the following is not equal to $\frac{5}{4}$?

(A) $\frac{10}{8}$ (B) $1\frac{1}{4}$ (C) $1\frac{3}{12}$ (D) $1\frac{1}{5}$ (E) $1\frac{10}{40}$

---

3 What is the largest difference that can be formed by subtracting two numbers chosen from the set $\{-16,-4,0,2,4,12\}$?

(A) 10 (B) 12 (C) 16 (D) 28 (E) 48

---

4 During the softball season, Judy had 35 hits. Among her hits were 1 home run, 1 triple and 5 doubles. The rest of her hits were single. What percent of her hits were single?

(A) 28% (B) 35% (C) 70% (D) 75% (E) 80%

5

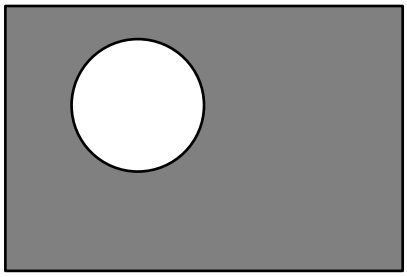

A circle of diameter 1 is removed from a 2×3 rectangle, as shown. Which whole number is closest to the area of the shaded region?

(A) 1 (B) 2 (C) 3 (D) 4 (E) 5

6

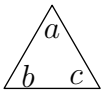

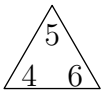

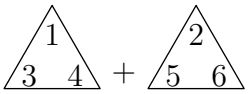

Suppose that

means $a+b-c$.
For example,

is $5+4-6=3$.
Then the sum

is

(A) -2 (B) -1 (C) 0 (D) 1 (E) 2

---

7 The digit-sum of 998 is $9+9+8=26$. How many 3-digit whole numbers, whose digit-sum is 26, are even?

(A) 1 (B) 2 (C) 3 (D) 4 (E) 5

---

8 A store owner bought 1500 pencils at $\$0.10$ each. If he sells them for $\$0.25$ each, how many of them must he sell to make a profit of exactly $\$100.00?$

(A) 400 (B) 667 (C) 1000 (D) 1500 (E) 1900

9

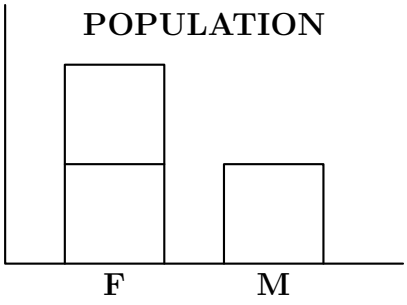

The population of a small town is 480. The graph indicates the number of females and males in the town, but the vertical scale-values are omitted. How many males live in the town?

(A) 120 (B) 160 (C) 200 (D) 240 (E) 360

10

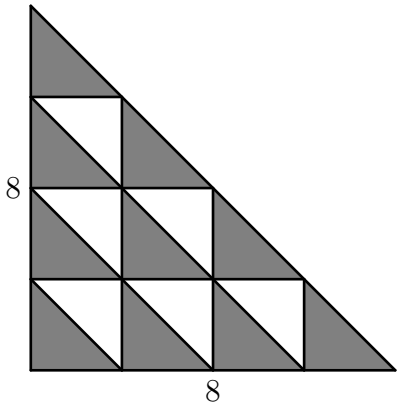

An isosceles right triangle with legs of length 8 is partitioned into 16 congruent triangles as shown. The shaded area is

(A) 10 (B) 20 (C) 32 (D) 40 (E) 64

11

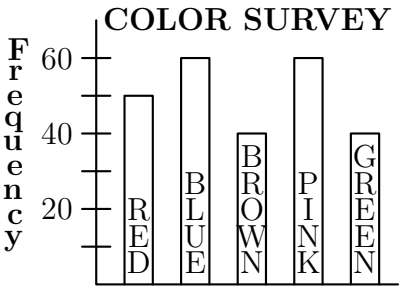

The bar graph shows the results of a survey on color preferences. What percent preferred blue?

(A) 20% (B) 24% (C) 30% (D) 36% (E) 42%

---

12 The five tires of a car (four road tires and a full-sized spare) were rotated so that each tire was used the same number of miles during the first $30,000$ miles the car traveled. For how many miles was each tire used?

(A) 6000 (B) 7500 (C) $24,000$ (D) $30,000$ (E) $37,500$

---

13 Five test scores have a mean (average score) of 90, a median (middle score) of 91 and a mode (most frequent score) of 94. The sum of the two lowest test scores is

(A) 170 (B) 171 (C) 176 (D) 177 (E) not determined by the information given

---

14 When four gallons are added to a tank that is one-third full, the tank is then one-half full. The capacity of the tank in gallons is

(A) 8 (B) 12 (C) 20 (D) 24 (E) 48

---

15 What is the 1992nd letter in this sequence?

ABCDEDCBAABCDEDCBAABCDEDCBAABCDEDC $\cdots$

(A) A (B) B (C) C (D) D (E) E

16

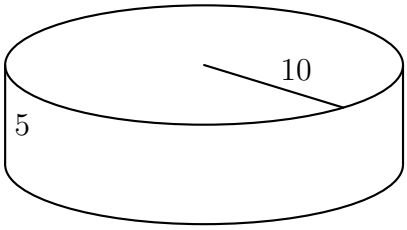

Which cylinder has twice the volume of the cylinder shown above?

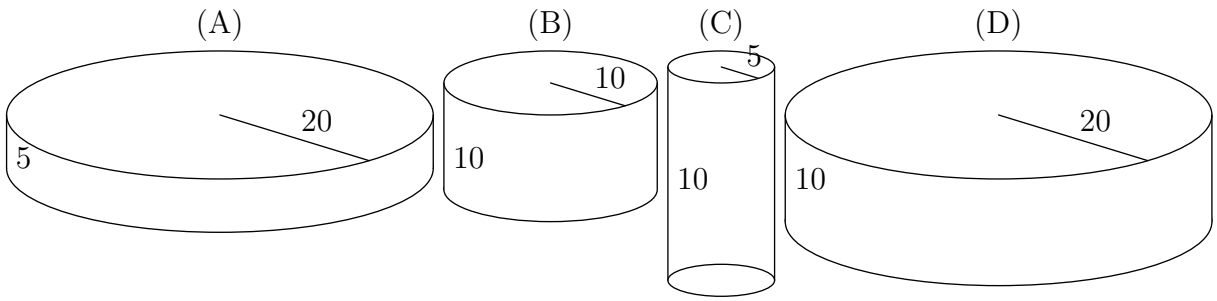

(E) None of the above

17

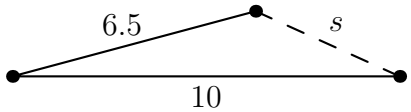

The sides of a triangle have lengths 6.5, 10, and s, where s is a whole number. What is the smallest possible value of s?

(A) 3 (B) 4 (C) 5 (D) 6 (E) 7

---

18 On a trip, a car traveled 80 miles in an hour and a half, then was stopped in traffic for 30 minutes, then traveled 100 miles during the next 2 hours. What was the car's average speed in miles per hour for the 4-hour trip?

(A) 45 (B) 50 (C) 60 (D) 75 (E) 90

---

19 The distance between the 5th and 26th exits on an interstate highway is 118 miles. If any two exits are at least 5 miles apart, then what is the largest number of miles there can be between two consecutive exits that are between the 5th and 26th exits?

(A) 8 (B) 13 (C) 18 (D) 47 (E) 98

20

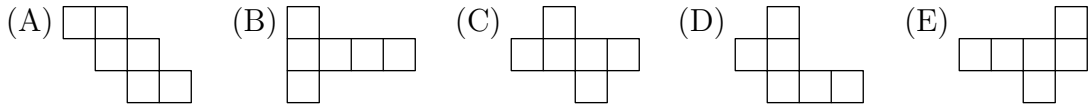

Which pattern of identical squares could NOT be folded along the lines shown to form a cube?

© 2022 AoPS Incorporated

21

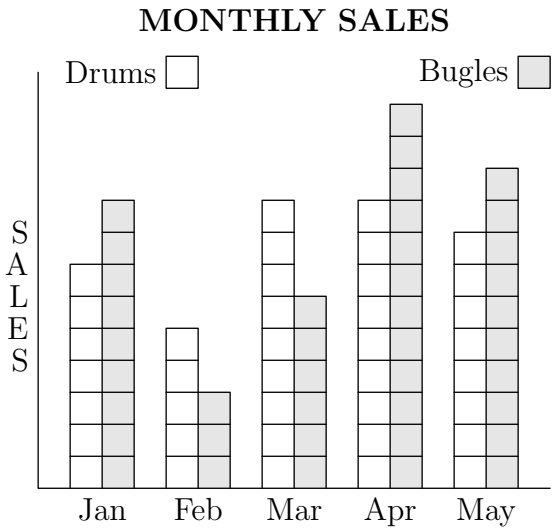

Northside's Drum and Bugle Corps raised money for a trip. The drummers and bugle players kept separate sales records. According to the double bar graph, in what month did one group's sales exceed the other's by the greatest percent?

(A) Jan (B) Feb (C) Mar (D) Apr (E) May

22

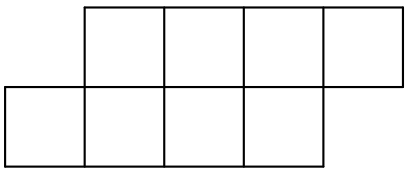

Eight 1×1 square tiles are arranged as shown so their outside edges form a polygon with a perimeter of 14 units. Two additional tiles of the same size are added to the figure so that at least one side of each tile is shared with a side of one of the squares in the original figure. Which of the following could be the perimeter of the new figure?

(A) 15 (B) 17 (C) 18 (D) 19 (E) 20

---

23 If two dice are tossed, the probability that the product of the numbers showing on the tops of the dice is greater than 10 is

(A) $\frac{3}{7}$ (B) $\frac{17}{36}$ (C) $\frac{1}{2}$ (D) $\frac{5}{8}$ (E) $\frac{11}{12}$

© 2022 AoPS Incorporated

24

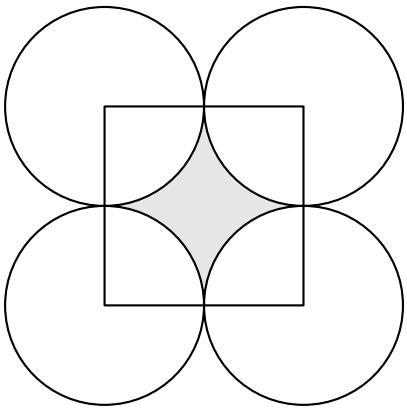

Four circles of radius 3 are arranged as shown. Their centers are the vertices of a square. The area of the shaded region is closest to

(A) 7.7 (B) 12.1 (C) 17.2 (D) 18 (E) 27

---

25 One half of the water is poured out of a full container. Then one third of the remainder is poured out. Continue the process: one fourth of the remainder for the third pouring, one fifth of the remainder for the fourth pouring, etc. After how many pourings does exactly one tenth of the original water remain?

(A) 6 (B) 7 (C) 8 (D) 9 (E) 10

– `https://data.artofproblemsolving.com/images/maa_logo.png` These problems are copyright © Mathematical Association of America (`http://maa.org`).