AMC 10 2003

www.artofproblemsolving.com/community/c4801

by worthawholebean, rrusczyk

–	A
–	February 11th
1	What is the difference between the sum of the first 2003 even counting numbers and the sum of the first 2003 odd counting numbers? **(A)** 0 **(B)** 1 **(C)** 2 **(D)** 2003 **(E)** 4006
2	Members of the Rockham Soccer League buy socks and T-shirts. Socks cost $\$4$ per pair and each T-shirt costs $\$5$ more than a pair of socks. Each member needs one pair of socks and a shirt for home games and another pair of socks and a shirt for away games. If the total cost is $\$2366$, how many members are in the League? **(A)** 77 **(B)** 91 **(C)** 143 **(D)** 182 **(E)** 286
3	A solid box is 15 cm by 10 cm by 8 cm. A new solid is formed by removing a cube 3 cm on a side from each corner of this box. What percent of the original volume is removed? **(A)** 4.5 **(B)** 9 **(C)** 12 **(D)** 18 **(E)** 24
4	It takes Mary 30 minutes to walk uphill 1 km from her home to school, but it takes her only 10 minutes to walk from school to home along the same route. What is her average speed, in km/hr, for the round trip? **(A)** 3 **(B)** 3.125 **(C)** 3.5 **(D)** 4 **(E)** 4.5
5	Let d and e denote the solutions of $2x^2+3x-5=0$. What is the value of $(d-1)(e-1)$? **(A)** $-\frac{5}{2}$ **(B)** 0 **(C)** 3 **(D)** 5 **(E)** 6
6	Define $x\heartsuit y$ to be $\lvert x-y\rvert$ for all real numbers x and y. Which of the following statements is **not** true? **(A)** $x\heartsuit y = y\heartsuit x$ for all x and y **(B)** $2(x\heartsuit y) = (2x)\heartsuit(2y)$ for all x and y **(C)** $x\heartsuit 0 = x$ for all x **(D)** $x\heartsuit x = 0$ for all x **(E)** $x\heartsuit y > 0$ if $x \neq y$
7	How many non-congruent triangles with perimeter 7 have integer side lengths? **(A)** 1 **(B)** 2 **(C)** 3 **(D)** 4 **(E)** 5
8	What is the probability that a randomly drawn positive factor of 60 is less than 7? **(A)** $\frac{1}{10}$ **(B)** $\frac{1}{6}$ **(C)** $\frac{1}{4}$ **(D)** $\frac{1}{3}$ **(E)** $\frac{1}{2}$

© 2019 AoPS Incorporated

9 Simplify

$$\sqrt[3]{x\sqrt[3]{x\sqrt[3]{x\sqrt{x}}}}$$

(A) $\sqrt{x}$ **(B)** $\sqrt[3]{x^2}$ **(C)** $\sqrt[27]{x^2}$ **(D)** $\sqrt[54]{x}$ **(E)** $\sqrt[81]{x^{80}}$

10

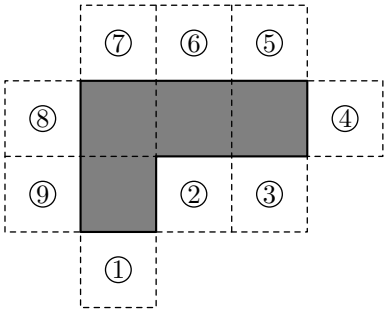

The polygon enclosed by the solid lines in the gure consists of 4 congruent squares joined edge-to-edge. One more congruent square is attached to an edge at one of the nine positions indicated. How many of the nine resulting polygons can be folded to form a cube with one face missing?

(A) 2 **(B)** 3 **(C)** 4 **(D)** 5 **(E)** 6

11 The sum of the two 5-digit numbers $AMC10$ and $AMC12$ is 123422. What is $A+M+C$?
(A) 10 **(B)** 11 **(C)** 12 **(D)** 13 **(E)** 14

12 A point (x,y) is randomly picked from inside the rectangle with vertices $(0,0)$, $(4,0)$, $(4,1)$, and $(0,1)$. What is the probability that $x<y$?
(A) $\frac{1}{8}$ **(B)** $\frac{1}{4}$ **(C)** $\frac{3}{8}$ **(D)** $\frac{1}{2}$ **(E)** $\frac{3}{4}$

13 The sum of three numbers is 20. The rst is 4 times the sum of the other two. The second is seven times the third. What is the product of all three?
(A) 28 **(B)** 40 **(C)** 100 **(D)** 400 **(E)** 800

14 Let n be the largest integer that is the product of exactly 3 distinct prime numbers, d, e, and $10d+e$, where d and e are single digits. What is the sum of the digits of n?
(A) 12 **(B)** 15 **(C)** 18 **(D)** 21 **(E)** 24

© 2019 AoPS Incorporated

15 What is the probability that an integer in the set $\{1, 2, 3, \ldots, 100\}$ is divisible by 2 and not divisible by 3?
(A) $\frac{1}{6}$ **(B)** $\frac{33}{100}$ **(C)** $\frac{17}{50}$ **(D)** $\frac{1}{2}$ **(E)** $\frac{18}{25}$

---

16 What is the units digit of 13^{2003}?
(A) 1 **(B)** 3 **(C)** 7 **(D)** 8 **(E)** 9

---

17 The number of inches in the perimeter of an equilateral triangle equals the number of square inches in the area of its circumscribed circle. What is the radius, in inches, of the circle?
(A) $\frac{3\sqrt{2}}{\pi}$ **(B)** $\frac{3\sqrt{3}}{\pi}$ **(C)** $\sqrt{3}$ **(D)** $\frac{6}{\pi}$ **(E)** $\sqrt{3}\pi$

---

18 What is the sum of the reciprocals of the roots of the equation

$$\frac{2003}{2004}x + 1 + \frac{1}{x} = 0?$$

(A) $-\frac{2004}{2003}$ **(B)** -1 **(C)** $\frac{2003}{2004}$ **(D)** 1 **(E)** $\frac{2004}{2003}$

19

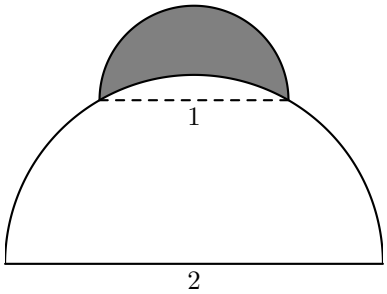

A semicircle of diameter 1 sits at the top of a semicircle of diameter 2, as shown. The shaded area inside the smaller semicircle and outside the larger semicircle is called a lune. Determine the area of this lune.

(A) $\frac{1}{6}\pi - \frac{\sqrt{3}}{4}$ **(B)** $\frac{\sqrt{3}}{4} - \frac{1}{12}\pi$ **(C)** $\frac{\sqrt{3}}{4} - \frac{1}{24}\pi$ **(D)** $\frac{\sqrt{3}}{4} + \frac{1}{24}\pi$ **(E)** $\frac{\sqrt{3}}{4} + \frac{1}{12}\pi$

---

20 A base-10 three-digit number n is selected at random. Which of the following is closest to the probability that the base-9 representation and the base-11 representation of n are both three-digit numerals?
(A) 0.3 **(B)** 0.4 **(C)** 0.5 **(D)** 0.6 **(E)** 0.7

---

21 Pat is to select six cookies from a tray containing only chocolate chip, oatmeal, and peanut butter cookies. There are at least six of each of these three kinds of cookies on the tray. How many different assortments of six cookies can be selected?
(A) 22 **(B)** 25 **(C)** 27 **(D)** 28 **(E)** 29

© 2019 AoPS Incorporated

22

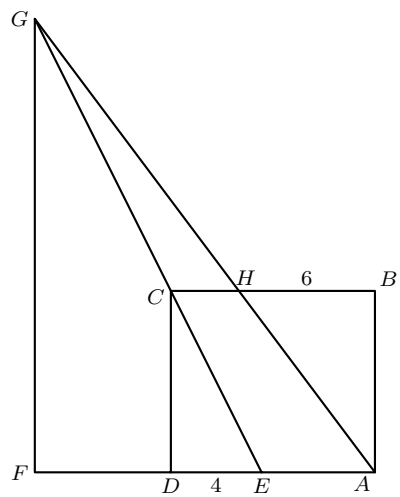

In rectangle $ABCD$, we have $AB = 8$, $BC = 9$, H is on $\overline{BC}$ with $BH = 6$, E is on $\overline{AD}$ with $DE = 4$, line EC intersects line AH at G, and F is on line AD with $\overline{GF} \perp \overline{AF}$. Find the length GF.

(A) 16 **(B)** 20 **(C)** 24 **(D)** 28 **(E)** 30

23

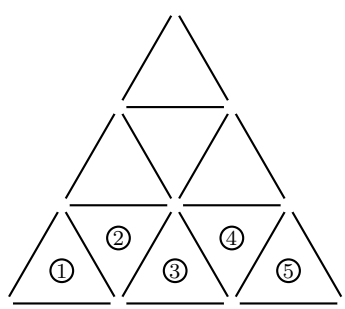

A large equilateral triangle is constructed by using toothpicks to create rows of small equilateral triangles. For example, in the gure we have 3 rows of small congruent equilateral triangles, with 5 small triangles in the base row. How many toothpicks would be needed to construct a large equilateral triangle if the base row of the triangle consists of 2003 small equilateral triangles?

(A) $1{,}004{,}004$ **(B)** $1{,}005{,}006$ **(C)** $1{,}507{,}509$ **(D)** $3{,}015{,}018$ **(E)** $6{,}021{,}018$

24 Sally has ve red cards numbered 1 through 5 and four blue cards numbered 3 through 6. She stacks the cards so that the colors alternate and so that the number on each red card divides evenly into the number on each neighboring blue card. What is the sum of the numbers on the middle three cards?
(A) 8 **(B)** 9 **(C)** 10 **(D)** 11 **(E)** 12

---

25 Let n be a 5-digit number, and let q and r be the quotient and remainder, respectively, when n is divided by 100. For how many values of n is $q+r$ divisible by 11?
(A) 8180 **(B)** 8181 **(C)** 8182 **(D)** 9000 **(E)** 9090

– B

– February 26th

---

1 Which of the following is the same as

$$\frac{2-4+6-8+10-12+14}{3-6+9-12+15-18+21}?$$

(A) -1 **(B)** $-\frac{2}{3}$ **(C)** $\frac{2}{3}$ **(D)** 1 **(E)** $\frac{14}{3}$

---

2 Al gets the disease algebritis and must take one green pill and one pink pill each day for two weeks. A green pill costs $\$1$ more than a pink pill, and Als pills cost a total of $\$546$ for the two weeks. How much does one green pill cost?
(A) $\$7$ **(B)** $\$14$ **(C)** $\$19$ **(D)** $\$20$ **(E)** $\$39$

---

3 The sum of 5 consecutive even integers is 4 less than the sum of the rst 8 consecutive odd counting numbers. What is the smallest of the even integers?
(A) 6 **(B)** 8 **(C)** 10 **(D)** 12 **(E)** 14

4

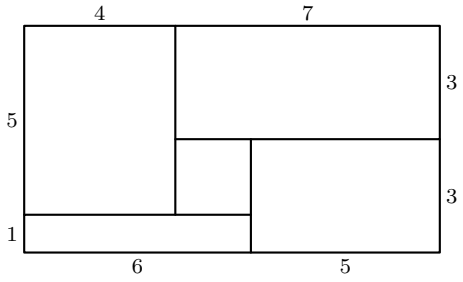

Rose fills each of the rectangular regions of her rectangular flower bed with a different type of flower. The lengths, in feet, of the rectangular regions in her flower bed are as shown in the gure. She plants one flower per square foot in each region. Asters cost $\$1$ each, begonias $\$1.50$ each, cannas $\$2$ each, dahlias $\$2.50$ each, and Easter lilies $\$3$ each. What is the least possible cost, in dollars, for her garden?

(A) 108 **(B)** 115 **(C)** 132 **(D)** 144 **(E)** 156

---

5 Moe uses a mower to cut his rectangular 90-foot by 150-foot lawn. The swath he cuts is 28 inches wide, but he overlaps each cut by 4 inches to make sure that no grass is missed. He walks at the rate of 5000 feet per hour while pushing the mower. Which of the following is closest to the number of hours it will take Moe to mow his lawn?
(A) 0.75 **(B)** 0.8 **(C)** 1.35 **(D)** 1.5 **(E)** 3

6

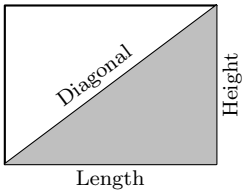

Many television screens are rectangles that are measured by the length of their diagonals. The ratio of the horizontal length to the height in a standard television screen is $4:3$. The horizontal length of a 27-inch television screen is closest, in inches, to which of the following?

(A) 20 **(B)** 20.5 **(C)** 21 **(D)** 21.5 **(E)** 22

---

7 The symbolism $\lfloor x \rfloor$ denotes the largest integer not exceeding x. For example. $\lfloor 3 \rfloor = 3$, and $\lfloor 9/2 \rfloor = 4$. Compute

$$\lfloor \sqrt{1} \rfloor + \lfloor \sqrt{2} \rfloor + \lfloor \sqrt{3} \rfloor + \cdots + \lfloor \sqrt{16} \rfloor.$$

(A) 35 **(B)** 38 **(C)** 40 **(D)** 42 **(E)** 136

---

8 The second and fourth terms of a geometric sequence are 2 and 6. Which of the following is a possible first term?
(A) $-\sqrt{3}$ **(B)** $-\frac{2\sqrt{3}}{3}$ **(C)** $-\frac{\sqrt{3}}{3}$ **(D)** $\sqrt{3}$ **(E)** 3

---

9 Find the value of x that satisfies the equation

$$25^{-2} = \frac{5^{48/x}}{5^{26/x} \cdot 25^{17/x}}.$$

(A) 2 **(B)** 3 **(C)** 5 **(D)** 6 **(E)** 9

---

10 Nebraska, the home of the AMC, changed its license plate scheme. Each old license plate consisted of a letter followed by four digits. Each new license plate consists of three letters followed by three digits. By how many times is the number of possible license plates increased?
(A) $\frac{26}{10}$ **(B)** $\frac{26^2}{10^2}$ **(C)** $\frac{26^2}{10}$ **(D)** $\frac{26^3}{10^3}$ **(E)** $\frac{26^3}{10^2}$

© 2019 AoPS Incorporated

11 A line with slope 3 intersects a line with slope 5 at the point $(10, 15)$. What is the distance between the x-intercepts of these two lines?
(A) 2 **(B)** 5 **(C)** 7 **(D)** 12 **(E)** 20

---

12 Al, Betty, and Clare split $\$1000$ among them to be invested in different ways. Each begins with a different amount. At the end of one year they have a total of $\$1500$. Betty and Clare have both doubled their money, whereas Al has managed to lose $\$100$. What was Als original portion?
(A) $\$250$ **(B)** $\$350$ **(C)** $\$400$ **(D)** $\$450$ **(E)** $\$500$

---

13 Let $\clubsuit(x)$ denote the sum of the digits of the positive integer x. For example, $\clubsuit(8) = 8$ and $\clubsuit(123) = 1 + 2 + 3 = 6$. For how many two-digit values of x is $\clubsuit(\clubsuit(x)) = 3$?
(A) 3 **(B)** 4 **(C)** 6 **(D)** 9 **(E)** 10

---

14 Given that $3^8 \cdot 5^2 = a^b$, where both a and b are positive integers, find the smallest possible value for $a + b$.
(A) 25 **(B)** 34 **(C)** 351 **(D)** 407 **(E)** 900

---

15 There are 100 players in a singles tennis tournament. The tournament is single elimination, meaning that a player who loses a match is eliminated. In the first round, the strongest 28 players are given a bye, and the remaining 72 players are paired off to play. After each round, the remaining players play in the next round. The match continues until only one player remains unbeaten. The total number of matches played is
(A) a prime number **(B)** divisible by 2 **(C)** divisible by 5 **(D)** divisible by 7 **(E)** divisible by 11

---

16 A restaurant offers three desserts, and exactly twice as many appetizers as main courses. A dinner consists of an appetizer, a main course, and a dessert. What is the least number of main courses that the restaurant should offer so that a customer could have a different dinner each night in the year 2003?
(A) 4 **(B)** 5 **(C)** 6 **(D)** 7 **(E)** 8

---

17 An ice cream cone consists of a sphere of vanilla ice cream and a right circular cone that has the same diameter as the sphere. If the ice cream melts, it will exactly ll the cone. Assume that the melted ice cream occupies 75% of the volume of the frozen ice cream. What is the ratio of the cones height to its radius?
(A) $2:1$ **(B)** $3:1$ **(C)** $4:1$ **(D)** $16:3$ **(E)** $6:1$

---

18 What is the largest integer that is a divisor of

$$(n+1)(n+3)(n+5)(n+7)(n+9)$$

for all positive even integers n?
(A) 3 **(B)** 5 **(C)** 11 **(D)** 15 **(E)** 165

© 2019 AoPS Incorporated

19

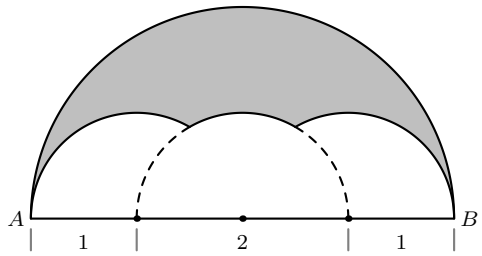

Three semicircles of radius 1 are constructed on diameter AB of a semicircle of radius 2. The centers of the small semicircles divide $\overline{AB}$ into four line segments of equal length, as shown. What is the area of the shaded region that lies within the large semicircle but outside the smaller semicircles?

(A) $\pi - \sqrt{3}$ **(B)** $\pi - \sqrt{2}$ **(C)** $\frac{\pi+\sqrt{2}}{2}$ **(D)** $\frac{\pi+\sqrt{3}}{2}$ **(E)** $\frac{7}{6}\pi - \frac{\sqrt{3}}{2}$

20

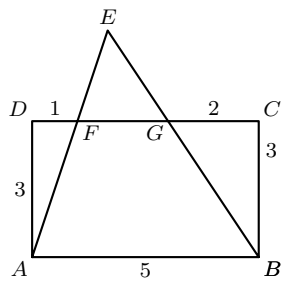

In rectangle $ABCD$, $AB = 5$ and $BC = 3$. Points F and G are on $\overline{CD}$ so that $DF = 1$ and $GC = 2$. Lines AF and BG intersect at E. Find the area of $\triangle AEB$.

(A) 10 **(B)** $\frac{21}{2}$ **(C)** 12 **(D)** $\frac{25}{2}$ **(E)** 15

---

21 A bag contains two red beads and two green beads. You reach into the bag and pull out a bead, replacing it with a red bead regardless of the color you pulled out. What is the probability that all beads in the bag are red after three such replacements?
(A) $\frac{1}{8}$ **(B)** $\frac{5}{32}$ **(C)** $\frac{9}{32}$ **(D)** $\frac{3}{8}$ **(E)** $\frac{7}{16}$

---

22 A clock chimes once at 30 minutes past each hour and chimes on the hour according to the hour. For example, at 1 PM there is one chime and at noon and midnight there are twelve chimes. Starting at 11:15 AM on February $26, 2003$, on what date will the 2003rd chime occur?
(A) March 8 **(B)** March 9 **(C)** March 10 **(D)** March 20 **(E)** March 21

© 2019 AoPS Incorporated

23

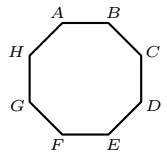

A regular octagon $ABCDEFGH$ has an area of one square unit. What is the area of the rectangle $ABEF$?

(A) $1-\frac{\sqrt{2}}{2}$ **(B)** $\frac{\sqrt{2}}{4}$ **(C)** $\sqrt{2}-1$ **(D)** $\frac{1}{2}$ **(E)** $\frac{1+\sqrt{2}}{4}$

---

24 The rst four terms in an arithmetic sequence are $x+y$, $x-y$, xy, and x/y, in that order. What is the fth term?
(A) $-\frac{15}{8}$ **(B)** $-\frac{6}{5}$ **(C)** 0 **(D)** $\frac{27}{20}$ **(E)** $\frac{123}{40}$

---

25 How many distinct four-digit numbers are divisible by 3 and have 23 as their last two digits?
(A) 27 **(B)** 30 **(C)** 33 **(D)** 81 **(E)** 90

–

These problems are copyright © Mathematical Association of America (http://maa.org).